Miss Cope's Class

Week 1

Writing

Lesson 1

Spelling task – Write 3 sentences using a tricky word in each.

no	**go**	**I**	**the**	**to**

Writing

Lesson 2

SPAG – Fill in the capital letters and full stops.

i went to the shop to buy some food

my dad likes to watch football

i have a dog called Boxer

Writing

Lesson 3

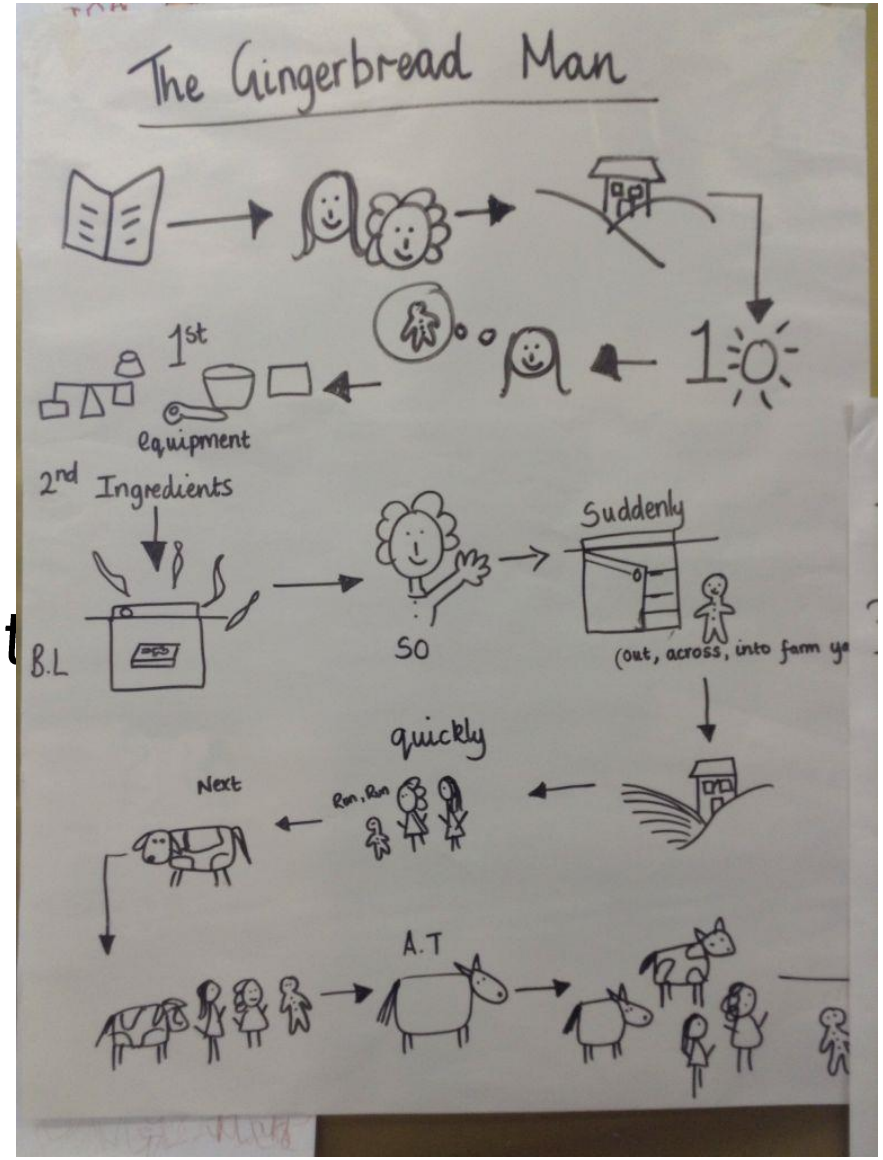

Plan for writing – Story map

Create a story map for the story of The Lit
Red Riding Hood.

Story map example for The Gingerbread Man.

Writing

Lesson 4

Box up the story

Beginning	
Middle	
End	

Writing

Lesson 5

Write the story using your plan and checklist.

Checklist	
finger spaces	
CL capital letters	
. full stops	
Independent spelling	

Maths

Lesson 1 – KW, CM, APS, LE WM, MD, RG, RT

https://vimeo.com/453688452

1 How many objects are there on each ten frame?

a)

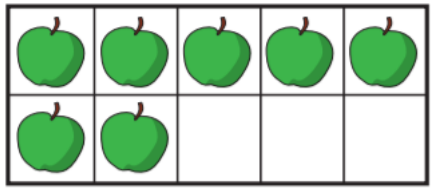

b)

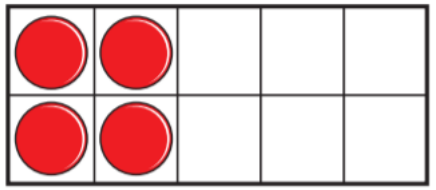

c)

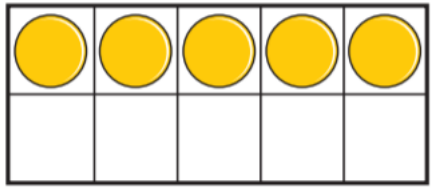

Lesson 1 –

https://vimeo.com/453417031

1

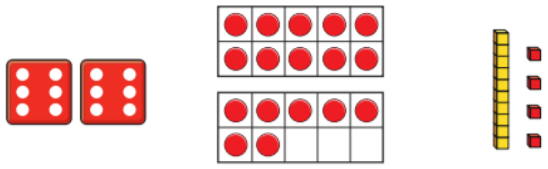

Match the picture to the numeral.

12 14 17

2

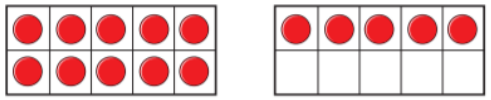

Here is a number.

a) What is the number?

b)

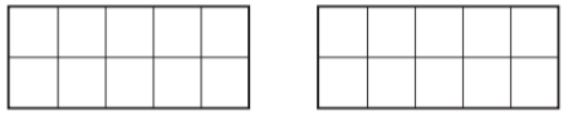

Use counters and ten frames.

Make this number in a different way.

Draw your counters.

Maths

- Lesson 2 – KW, CM, APS,LE MD, RG, RT
  https://vimeo.com/454749444

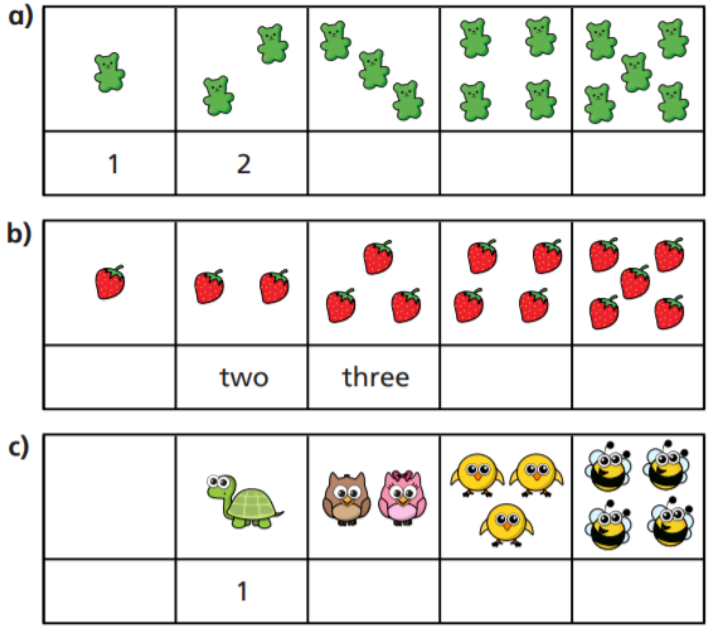

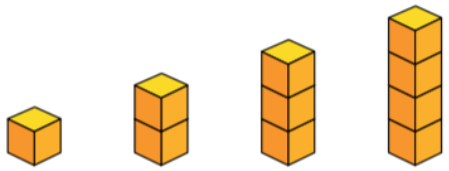

2 How many cubes are there?

Lesson 2 – WM,
https://vimeo.com/453417247

1 a)

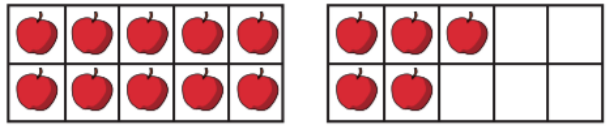

How many apples are there?

There is ☐ ten and ☐ ones.

There are ☐ apples.

b)

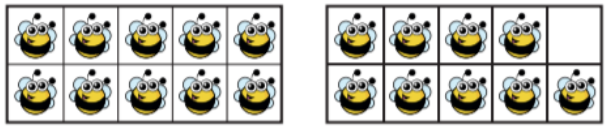

How many bees are there?

There is ☐ ten and ☐ ones.

There are ☐ bees.

Maths

- Lesson 3 – KW, CM, APS,LE MD, RG, RT

https://vimeo.com/454749876

1

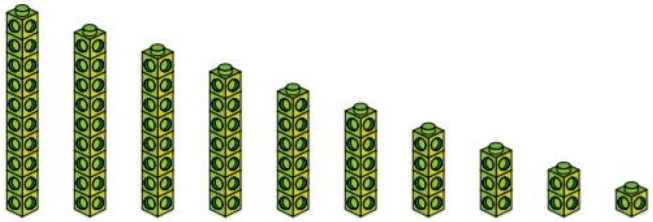

Complete the number track.

10	9	8							

2 Complete the number tracks.

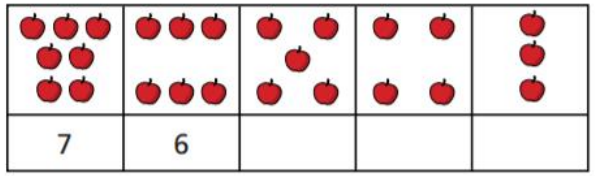

7	6			

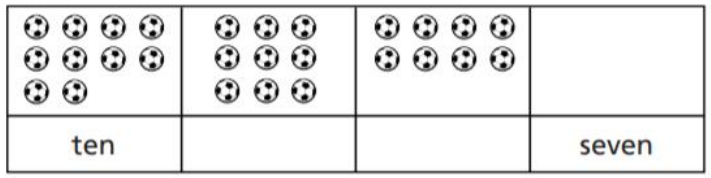

ten			seven

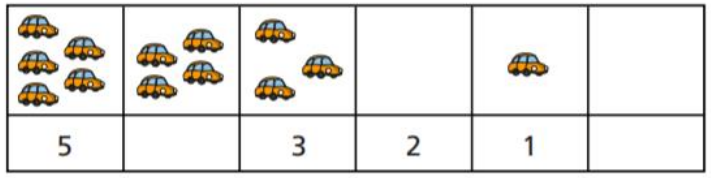

5		3	2	1	

Lesson 3 – WM,

https://vimeo.com/453417546

1

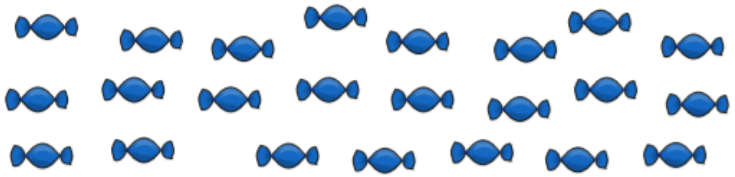

a) How many sweets are there?

b)

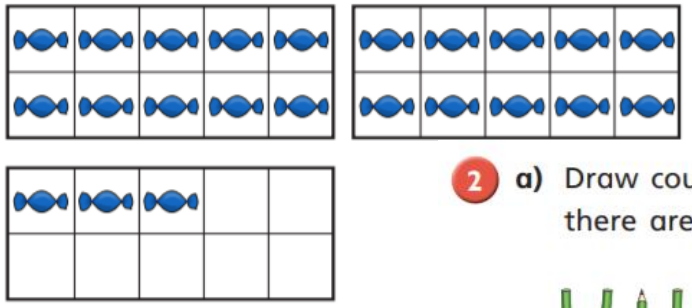

How many sweets are there?

2

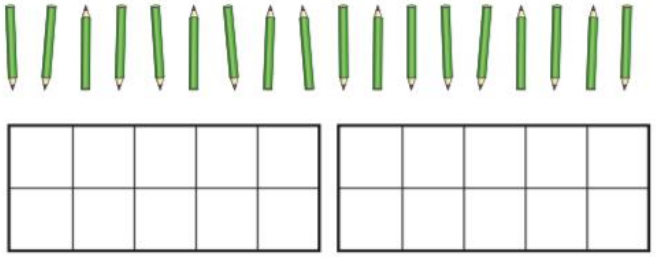

a) Draw counters to show how many pencils there are.

b) Complete the sentence.

There are ☐ pencils.

Maths

- Lesson 4 – KW, CM, APS, LE MD, RG, RT
https://vimeo.com/455207378

1

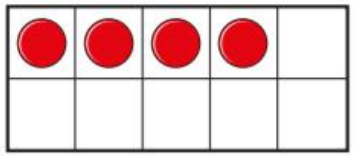

a) Draw one more than 4

b)

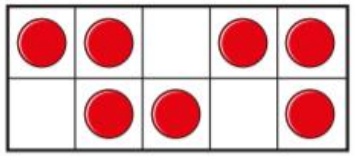

Draw one more than 7

c)

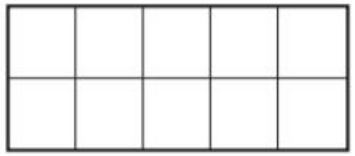

Draw one more than 5

2 **a)** Circle one more than 6

1	2	3	4	5	6	7	8

b) Circle one more than 1

1	2	3	4	5	6	7	8

Lesson 4 – WM,
https://vimeo.com/453417703

1

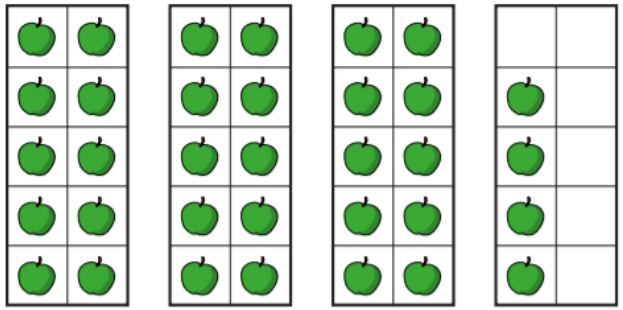

How many apples are there?

There are ☐ tens and ☐ ones.

There are ☐ apples.

2

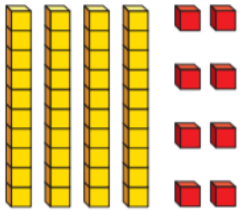

What number is shown?

There are ☐ tens and ☐ ones.

The number shown is ☐

3 Draw base 10 to show each number.

a) 23 **b)** 3 tens and 2 ones

4 Complete the number sentences.

a) 1 ten and 8 ones = ☐

b) ☐ = 2 tens and 5 ones

c) 41 = ☐ tens and ☐ one

d) 37 ones = ☐ tens and ☐ ones

e) 2 tens and 10 ones = ☐

Maths

- Lesson 5 – KW, CM, APS, LE MD, RG, RT
https://vimeo.com/455207567

1 Here is 4

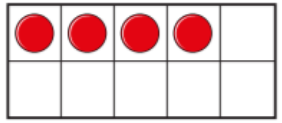

Tick one less than 4

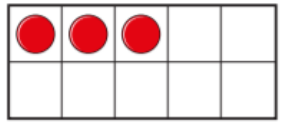

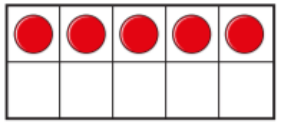

2

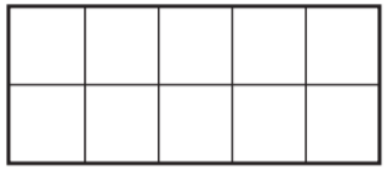

Draw one less than 7

3 **a)** Circle one less than 5

1	2	3	4	5	6	7	8

b) Circle one less than 6

1	2	3	4	5	6	7	8

Lesson 5 – WM,
https://vimeo.com/453561160

1 Tick the number sentences that are true.

Use cubes or counters to help you.

a) 12 is more than 13

b) 33 is less than 41

c) 2 tens and 8 ones is equal to twenty-eight

d) 40 + 8 is more than 30 + 9

e) Thirty-one is less than 3 tens

2 Write the missing phrase.

greater than | less than | equal to

a) 22 is _____ 29

b) 41 is _____ 4 tens

c) Forty-six is _____ 40 + 3

d) 40 + 8 is _____ one more than 47

Handwriting
Lesson 1

Nelson Handwriting

Words to practise

big

him

his

not

got

Handwriting
Lesson 2

Nelson Handwriting

Words to practise

up

mum

but

put

the

Handwriting
Lesson 3

Nelson Handwriting

Words to practise

will

that

this

then

Handwriting
Lesson 4

Nelson Handwriting

Words to practise

them

with

see

for

Handwriting
Lesson 5

Nelson Handwriting

Words to practise

was

you

they

all

are

Guided reading

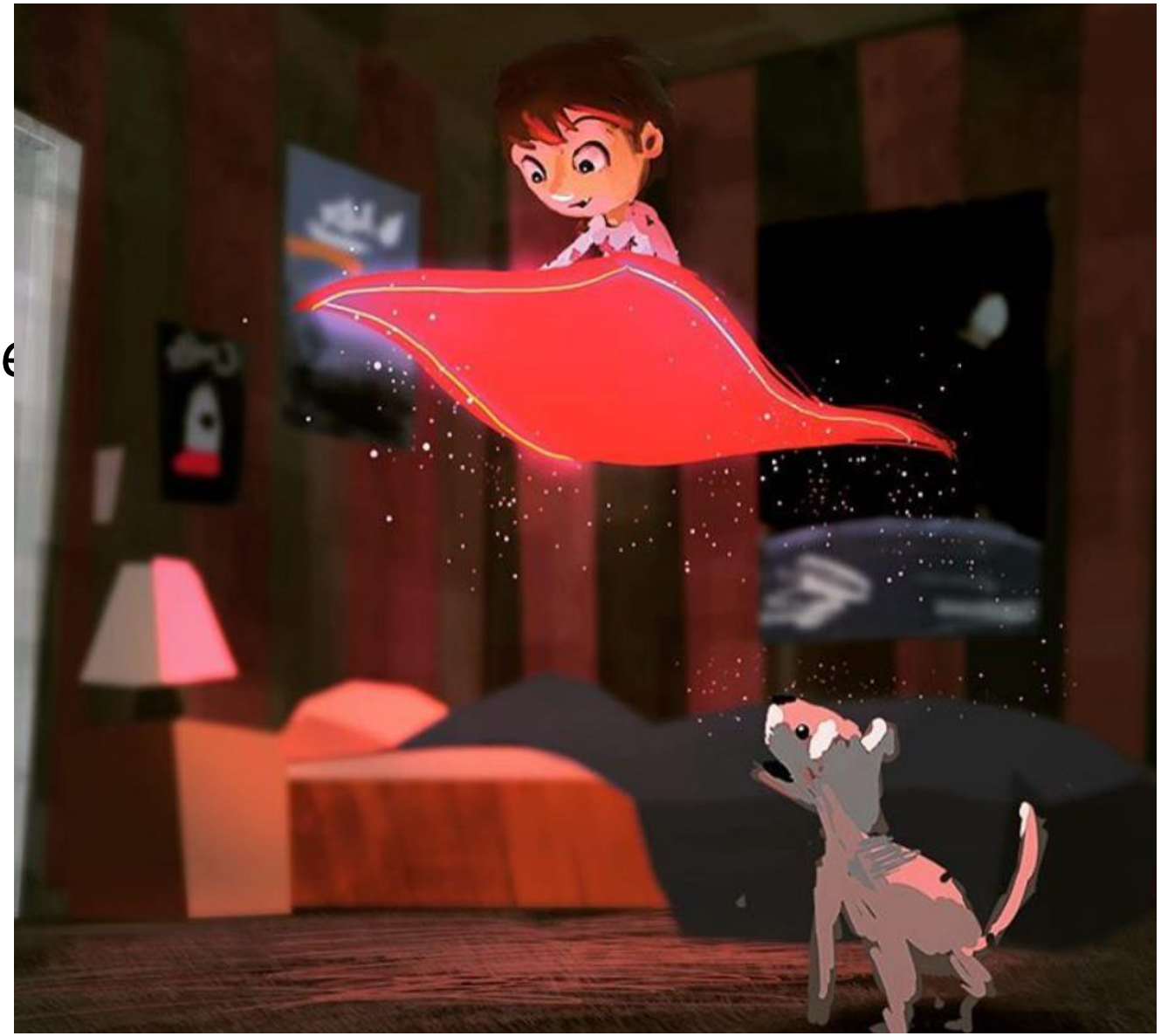

What is happening in the picture

How is the boy feeling?

How is the carpet flying?

Reading

Bug Club – Find your allocated book using your log in details.

Science

https://www.purplemash.com/#app/game/2diy/humanbody_labelling

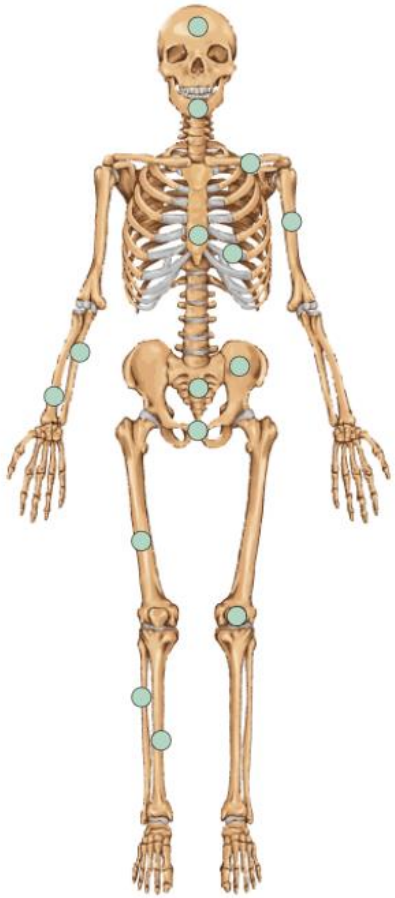

Label the different parts of the human body.

Theme

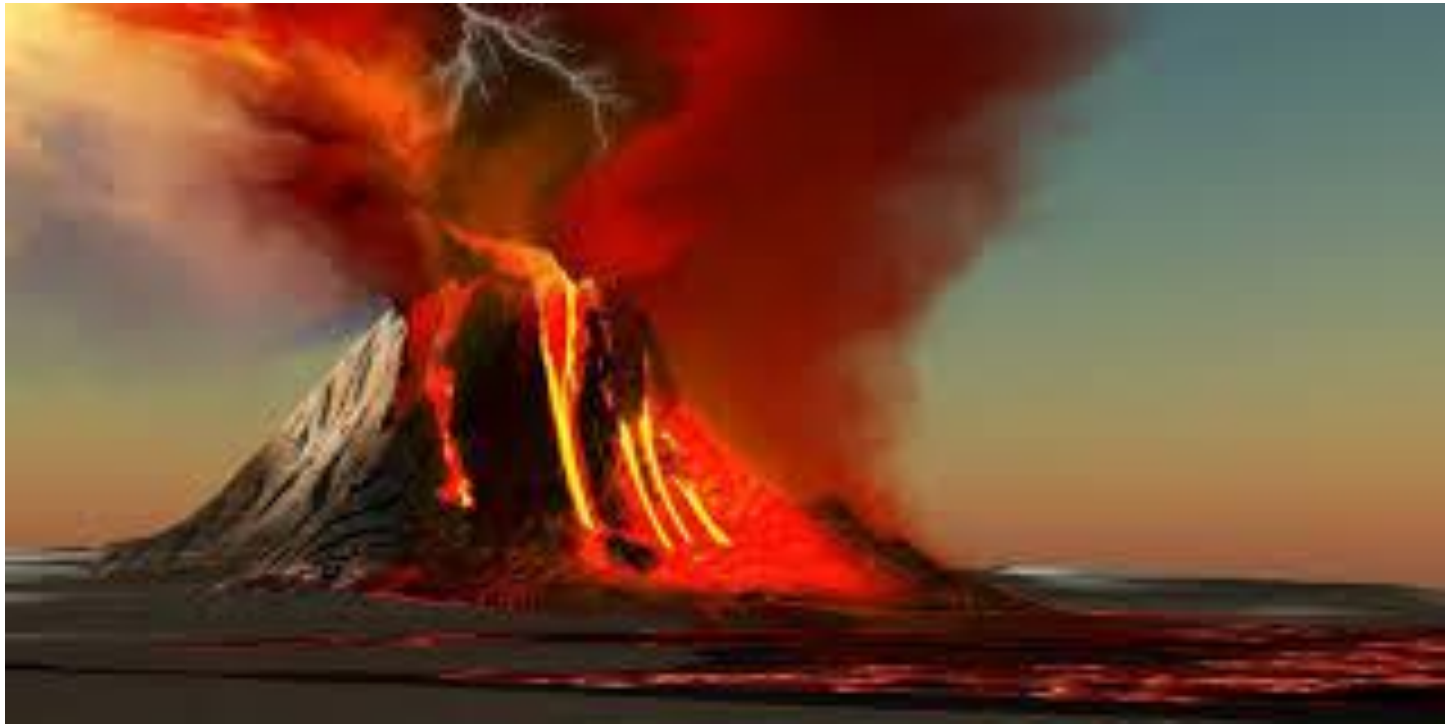

Draw a picture of an erupting volcano and label it.